Totally Tangled

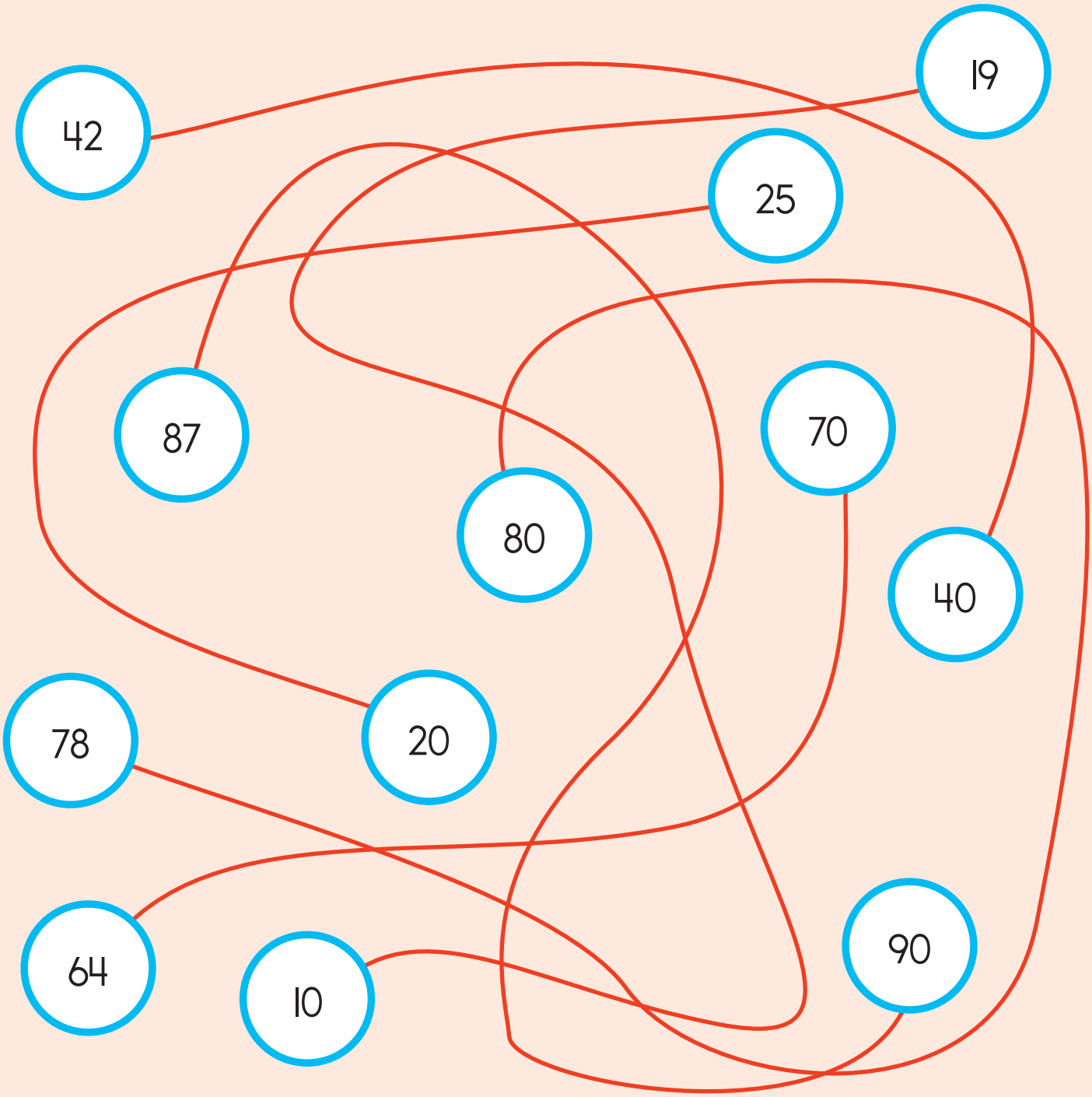

Each numbered circle is connected to another numbered circle. FIND the pairs of numbers, and COLOR any pair that shows a number with that number correctly rounded to the nearest ten.

HINT: Numbers that end in 1 through 4 get rounded down to the nearest ten, and numbers that end in 5 through 9 get rounded up to the nearest ten.

Roll It

ROLL a number cube, and WRITE the number in the first box. ROLL the number cube two more times, and WRITE the numbers in the second and third boxes. Then ROUND each number to the nearest ten and the nearest hundred.

HINT: Numbers that end in 1 through 49 get rounded down to the nearest hundred, and numbers that end in 50 through 99 get rounded up to the nearest hundred.

			Nearest Ten	Nearest Hundred

Just Right

WRITE each of the numbers to correctly complete the sentences. There may be more than one place to put a number, but you need to use every number.

HINT: Numbers that end in 1 through 49 get rounded down to the nearest hundred, and numbers that end in 50 through 99 get rounded up to the nearest hundred.

549	278	709	751	952
717	932	285	544	

1. _____ rounded to the nearest hundred is 300.
2. _____ rounded to the nearest ten is 540.
3. _____ rounded to the nearest hundred is 700.
4. _____ rounded to the nearest ten is 950.
5. _____ rounded to the nearest hundred is 500.
6. _____ rounded to the nearest ten is 280.
7. _____ rounded to the nearest hundred is 900.
8. _____ rounded to the nearest ten is 720.
9. _____ rounded to the nearest hundred is 800.

Fitting In

GUESS how many marbles are needed to fill the circle. WRITE your guess. Then turn the page to CHECK your guess.

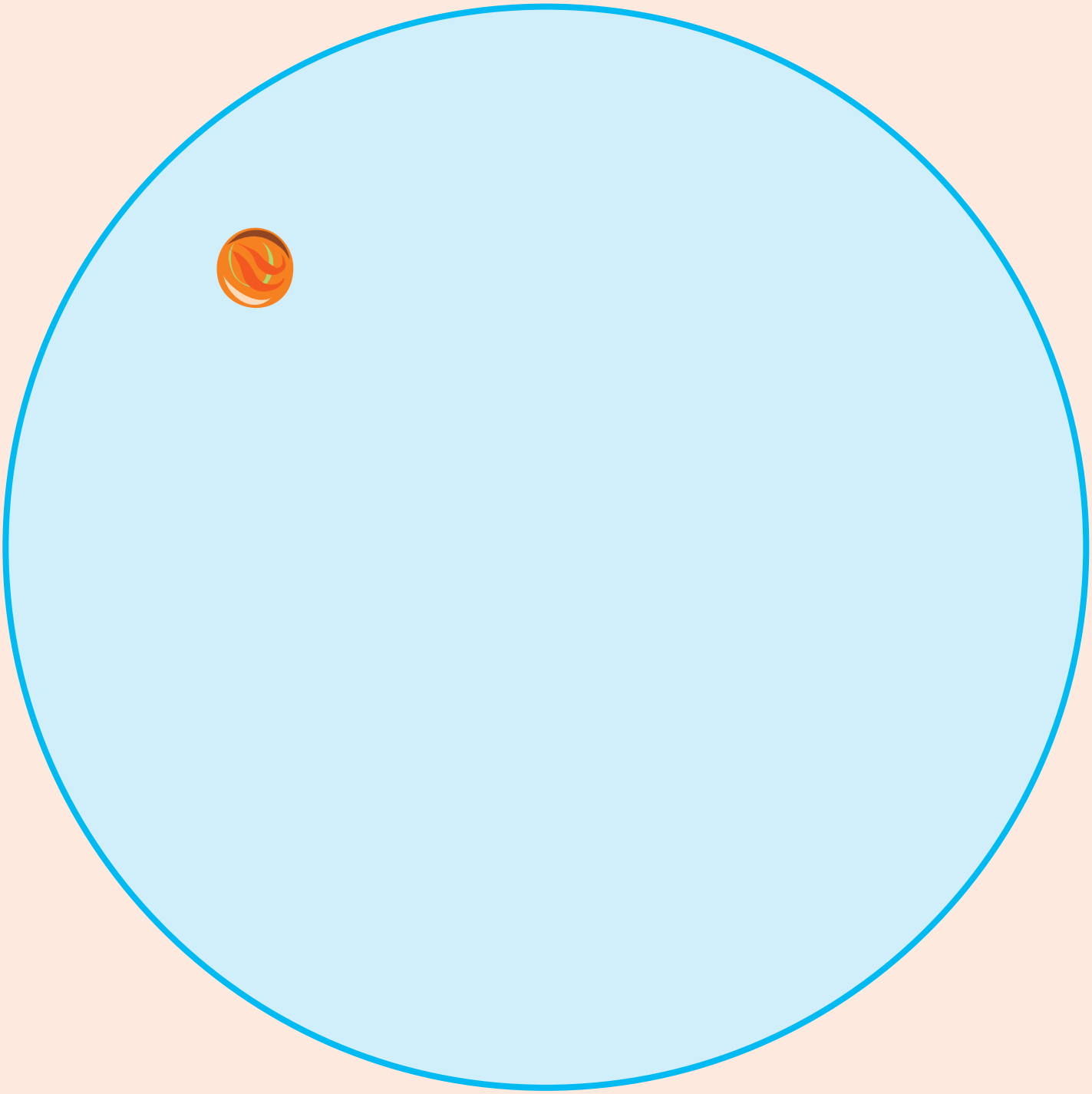

Guess: _____ marbles

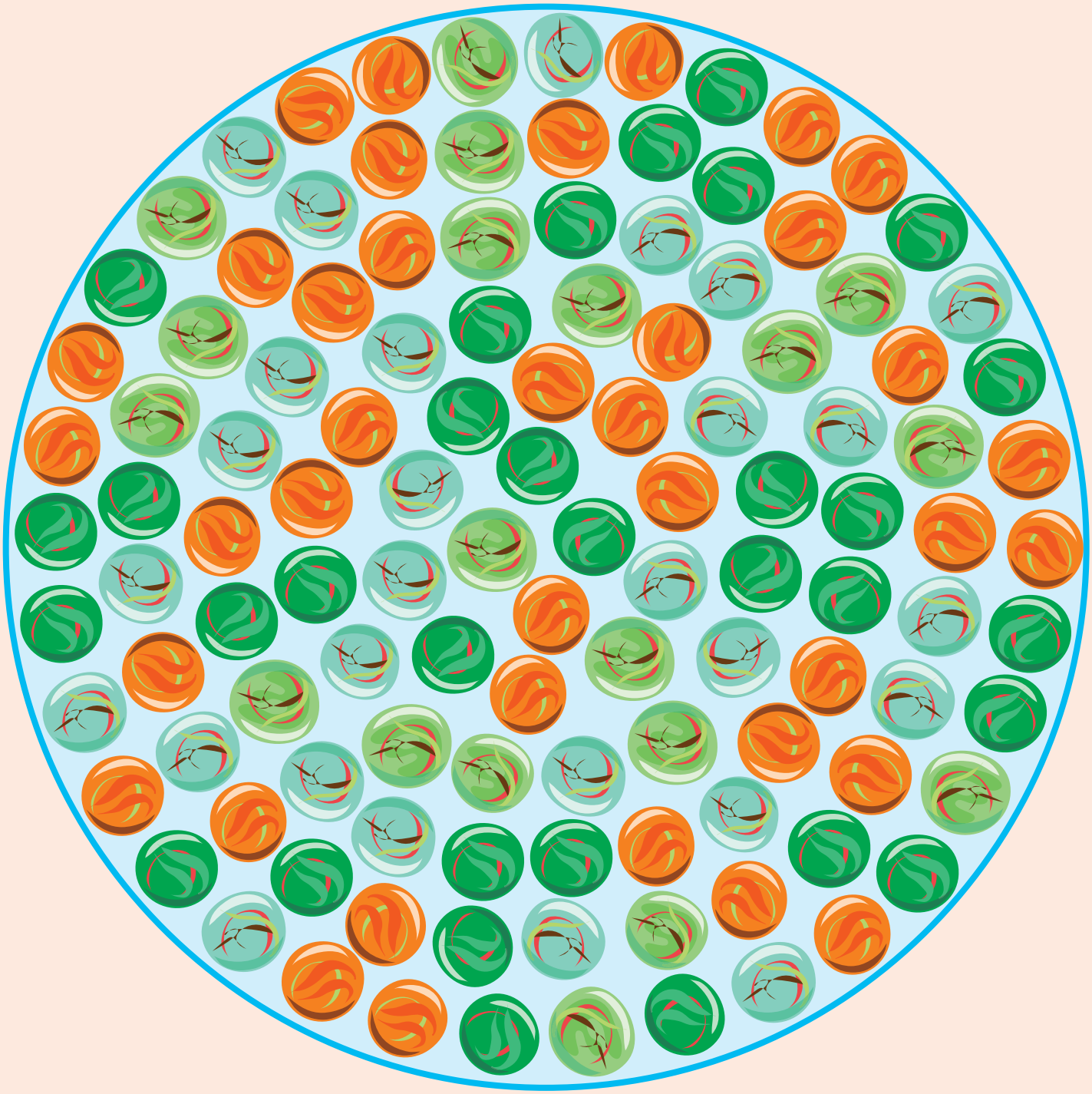

Check: _____ marbles

Fitting In

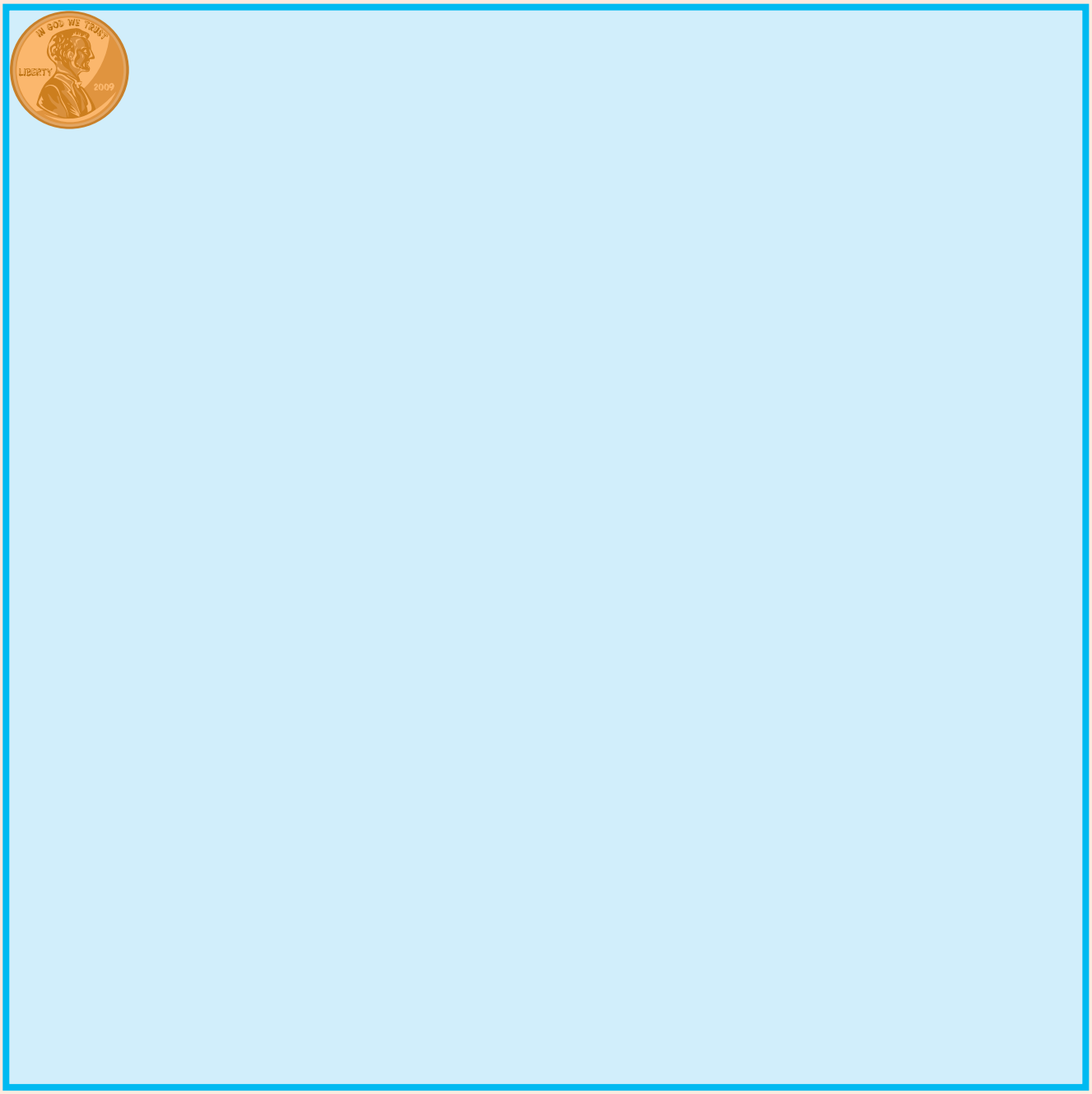

GUESS how many pennies are needed to fill the square. WRITE your guess. Then fill the square with pennies to CHECK your guess.

Guess: _____ pennies

Check: _____ pennies