Code Ruler

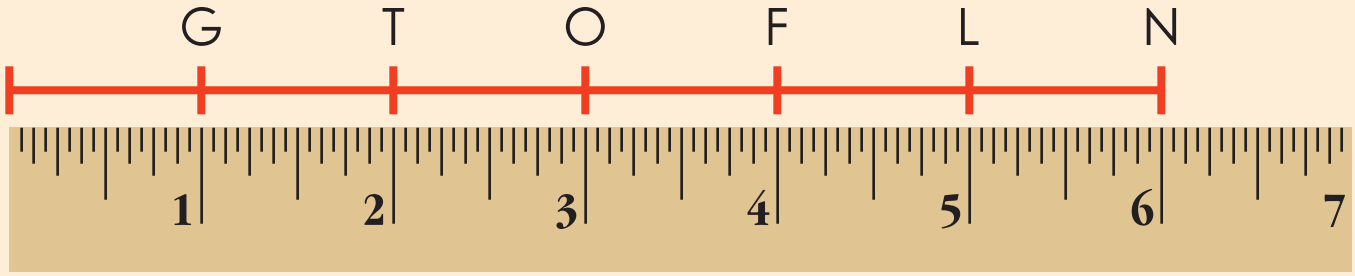

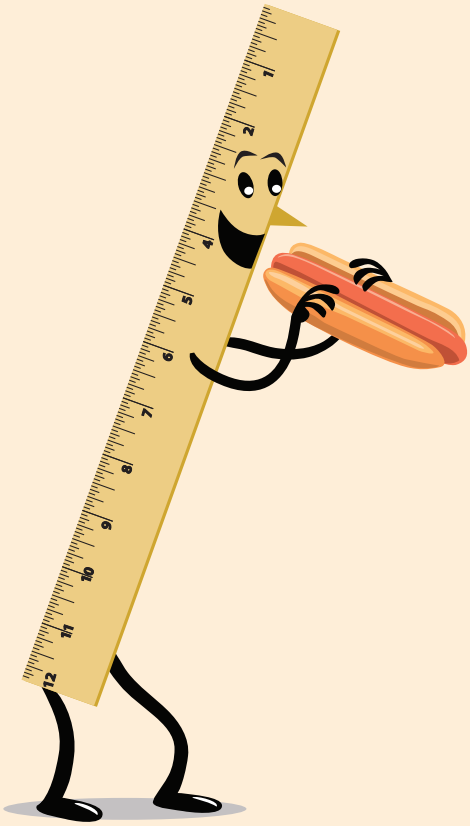

WRITE the letter that matches each measurement to answer the riddle.

What is a ruler's favorite kind of hot dog?

A _____ _____ _____ _____ _____ _____ _____ _____ .

4 in. 3 in. 3 in. 2 in. 5 in. 3 in. 6 in. 1 in.

Bowl of Candy

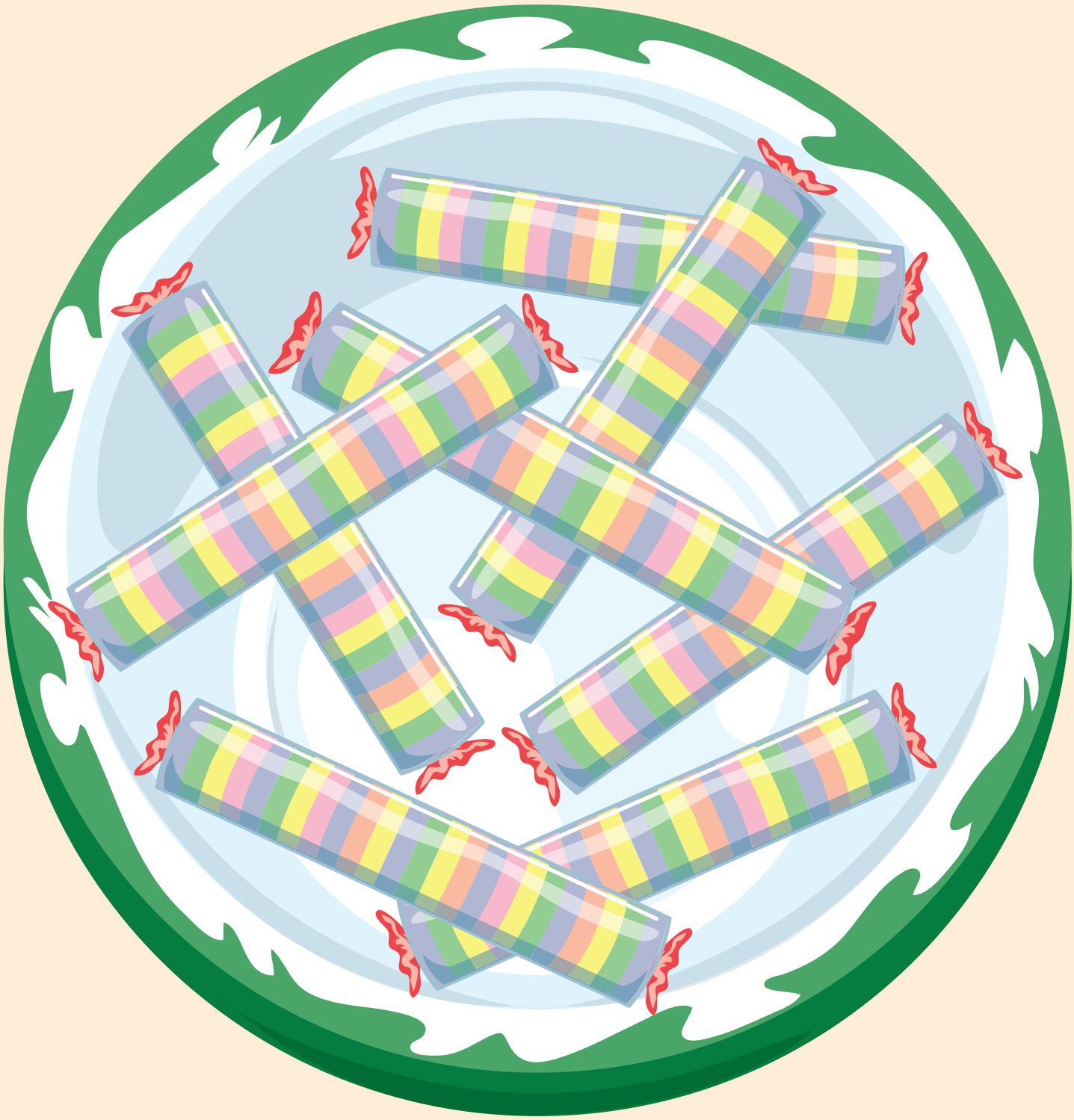

One pack of candy in the bowl is not the same length as the others. MEASURE each pack of candy in inches, and CIRCLE the one that is not the same length.

Code Ruler

WRITE the letter that matches each measurement to answer the riddle.

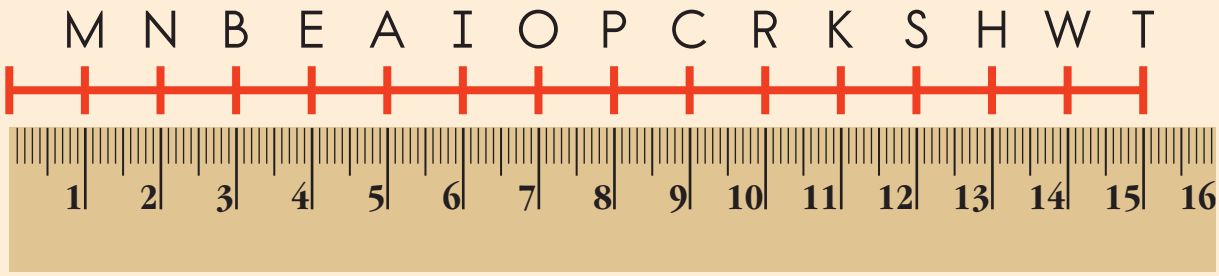

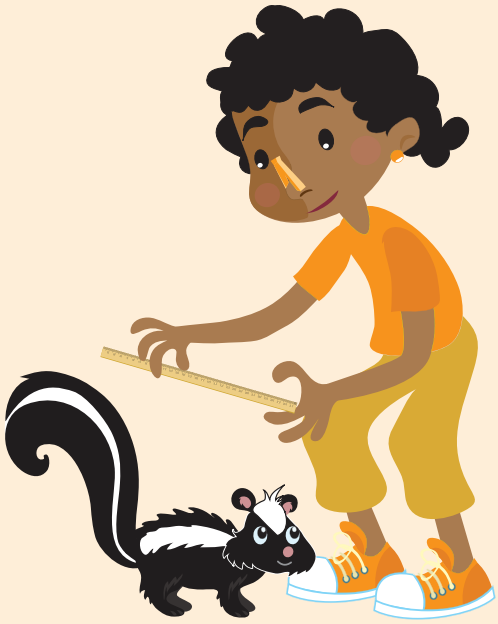

How do you measure a skunk?

____ ____ ____ ____ ____ ____ ____ ____ –

6 cm 2 cm 12 cm 9 cm 4 cm 2 cm 15 m 6 cm

____ ____ ____ ____ ____ ____ .

1 cm 4 cm 15 cm 4 cm 10 cm 12 cm

Pick a Pencil

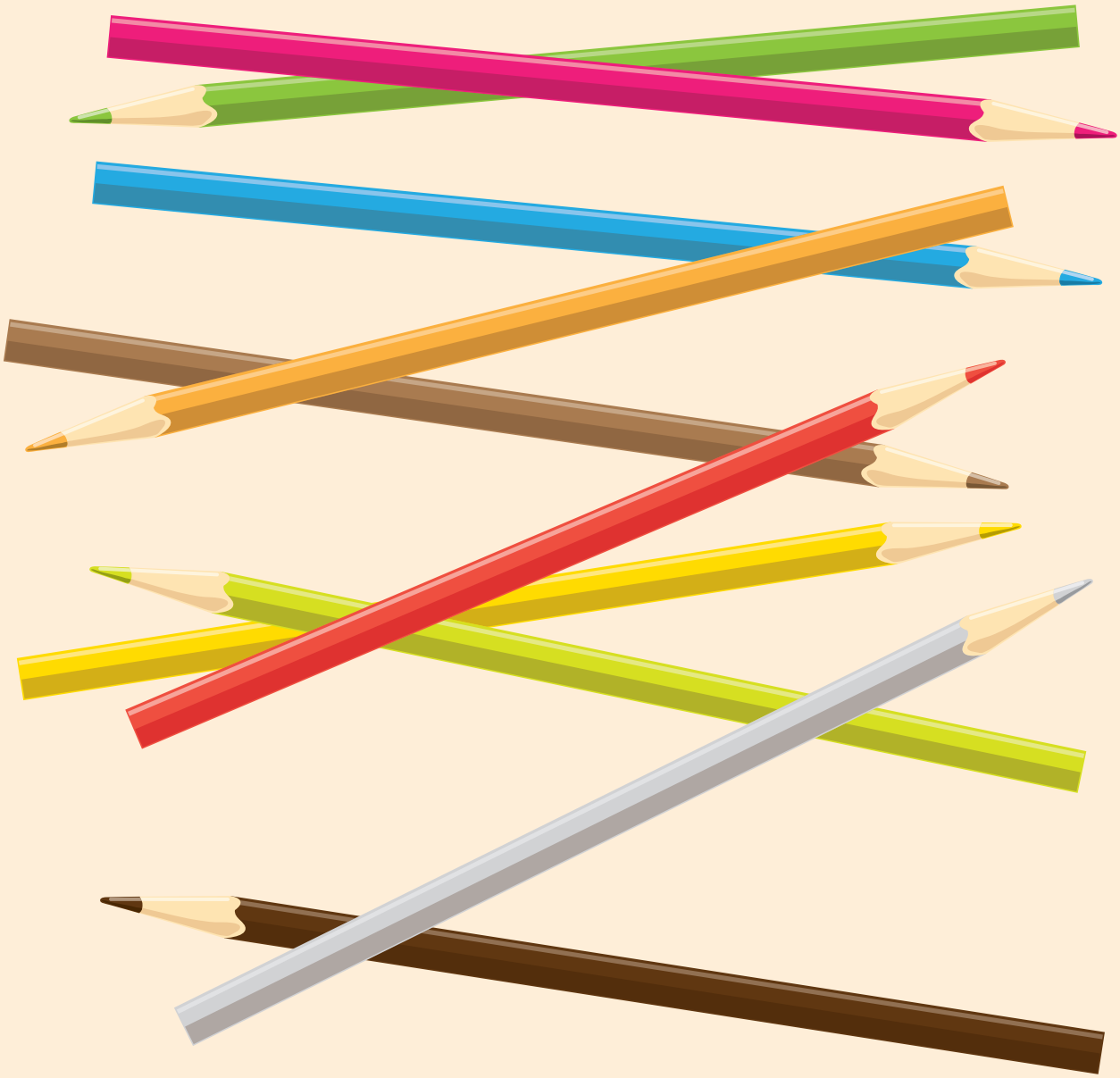

One colored pencil is not the same length as the others. MEASURE each pencil in centimeters, and CIRCLE the one that is not the same length.

Minigolf

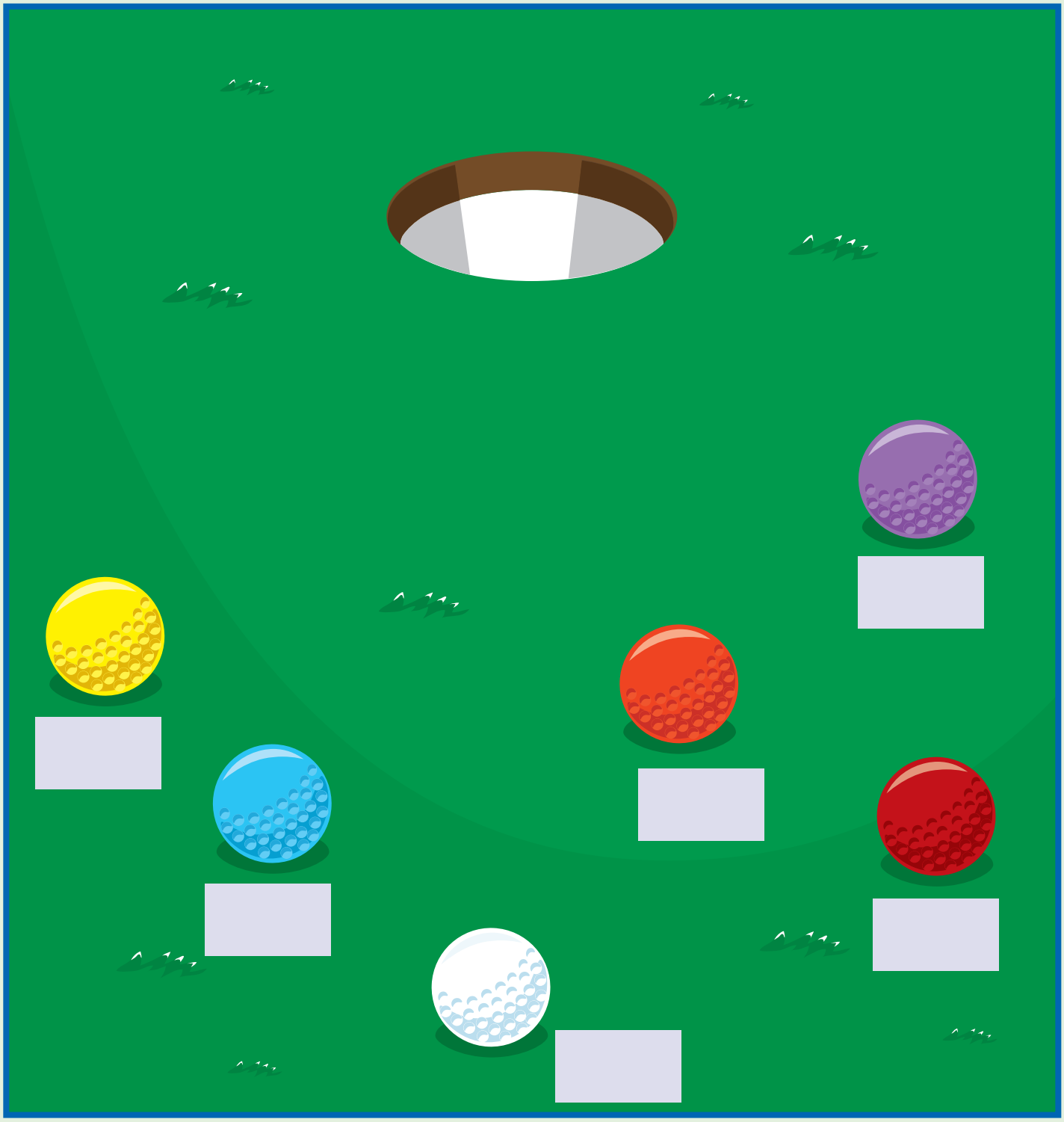

WRITE the numbers 1 through 6 on the golf balls so that 1 is the ball you think is closest to the hole and 6 is the golf ball you think is farthest away. Then MEASURE in inches to see if you're correct.